5. MATER AVEC DES PIÈCES LOURDES

Dans chaque diagramme, trouver le meilleur coup pour les blancs.

Indique ton coup à l'aide d'une flèche.

1
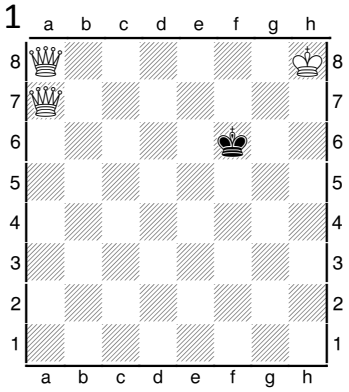

2
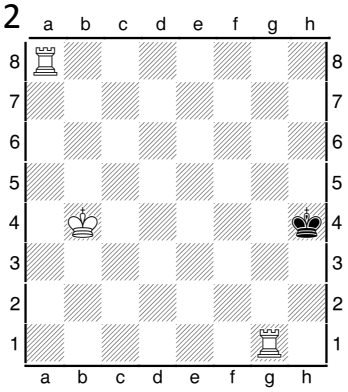

3
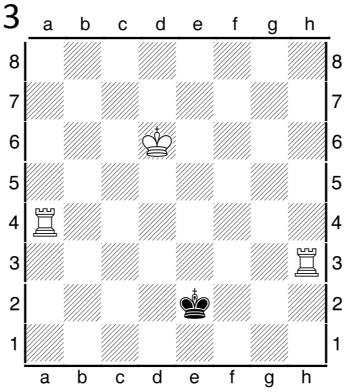

4
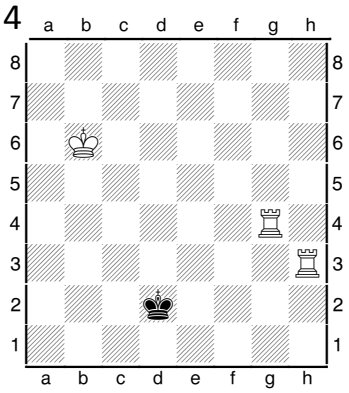

5
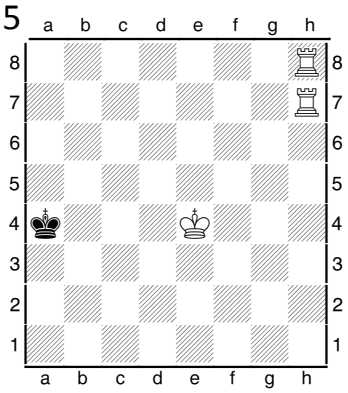

6
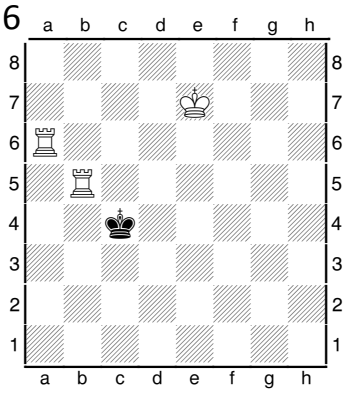

7
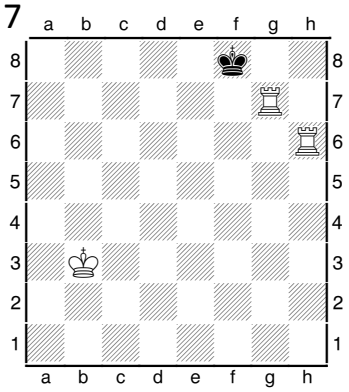

8
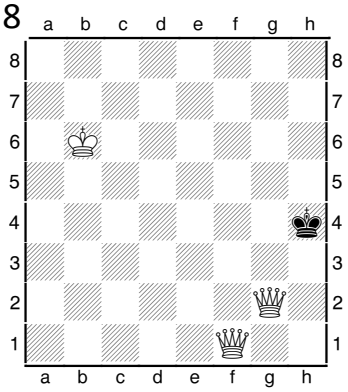

9
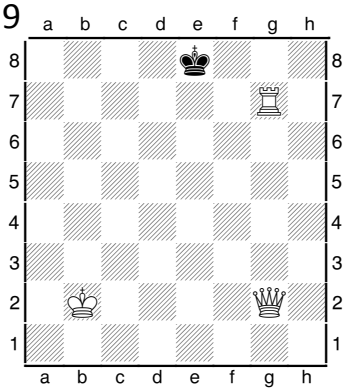

NOM : _____